Week 1 WC 20.04.2020

Maths :- We will be looking at the 3 times tables.

Look at PowerPoint 1

Activity sheet 1:

You can write your answers in your books or on paper. Just answer the questions that you feel confident with. I will send the answers out next week for you to check. Tweet me any questions and I will do what I can to help.

Question 1: SEE LAST SLIDE OF THE POWERPOINT

Question 2:

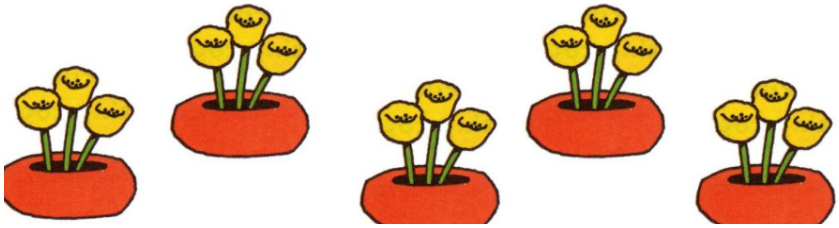

Mrs Hastings has planted some flowers in the garden. What two multiplications could she write down to show her total number of flowers?

There are _____ plant pots with _____ flowers in them. The calculation would be.

_____

There are _____ flowers in _____ plant pots. The calculation would be.

_____

Question 3:

I'm thinking of a number.
One of my factors is 3.
I am less than 15.

What number could I be? Write all the possibilities.

Activity sheet 2:

Question 1:

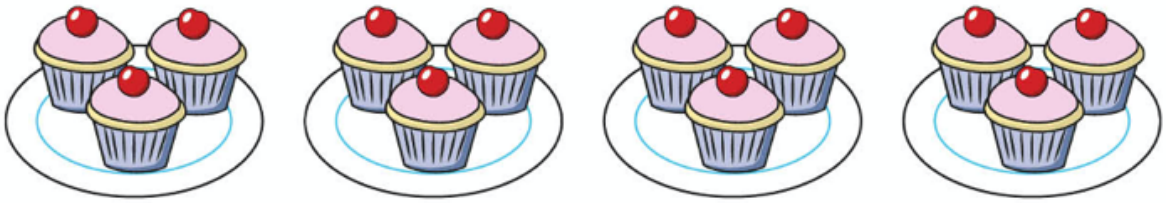

Copy and complete the statements into your book.

There are ☐ plates.

Each plate has ☐ cakes.

There are ☐ equal groups of ☐

Question 2:

Number the statements 1-4 and the representations A-D and then you can record in your books without needing to print anything.

3 equal groups of 4	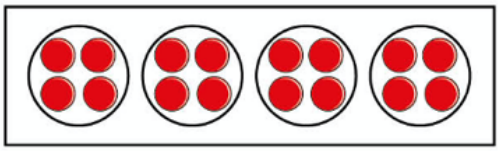
3 equal groups of 3	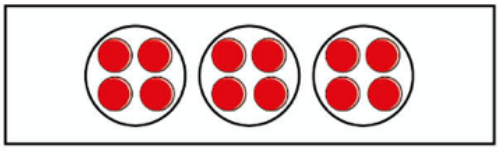
4 equal groups of 3	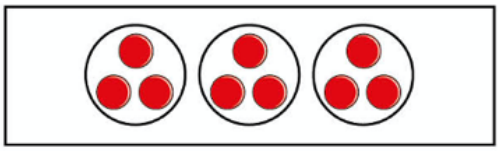
4 equal groups of 4	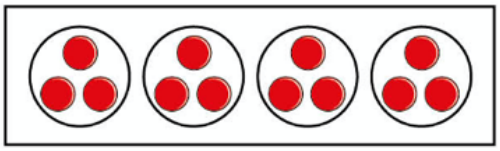

Question 3:

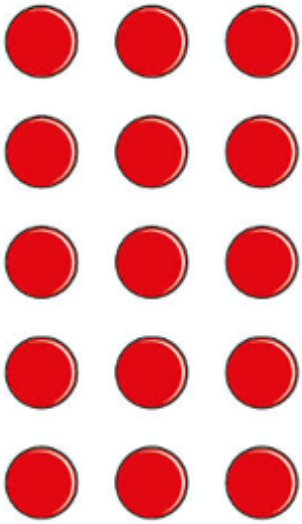

Write two multiplication sentences for this array:

$\square \times \square = \square$

$\square \times \square = \square$

Question 4:

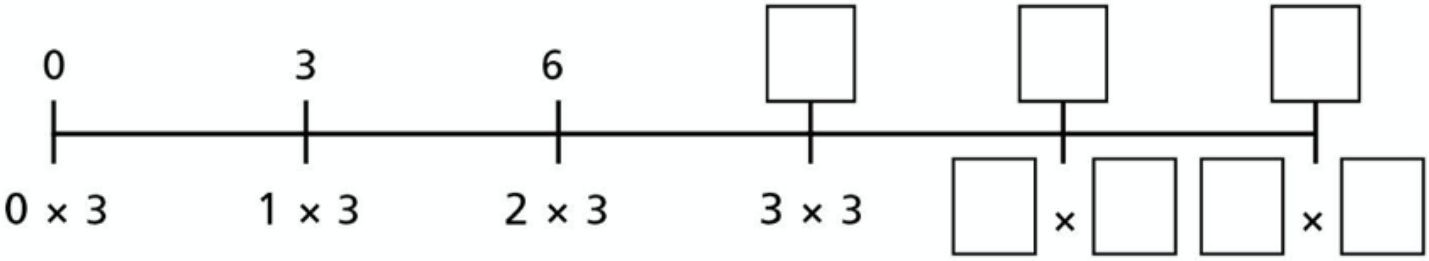

Copy and complete the number line.

Additional maths activities if you would like to do more: -

Create a poster with 3 times table.

Continue to practice your times tables on Times Table Rockstars.