Year 1 Maths
Week 8

Games

https://www.topmarks.co.uk/learning-to-count/place-value-basketball

https://www.topmarks.co.uk/learning-to-count/coconut-odd-or-even

Patterns and Connections

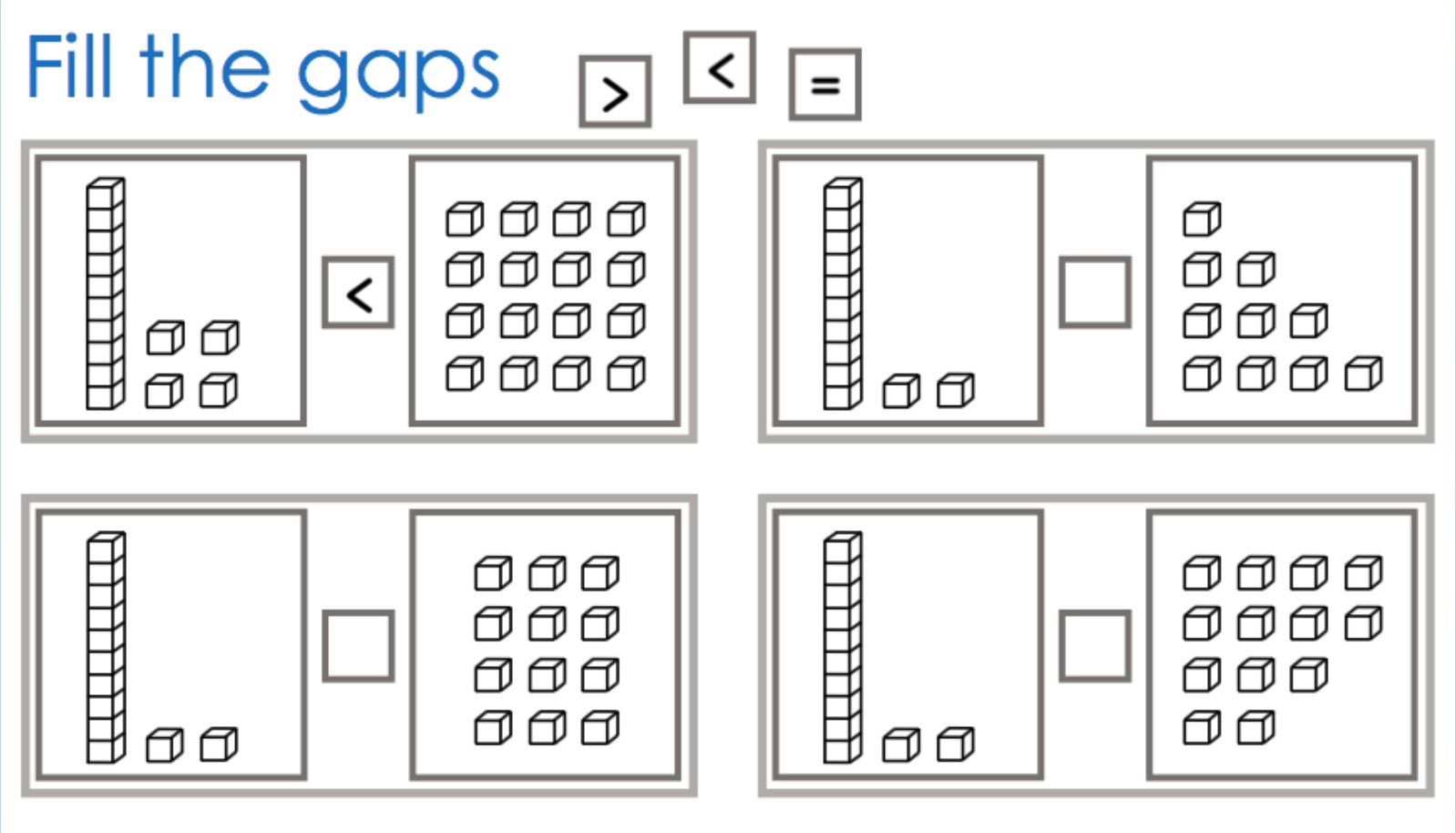

Odd and even numbers

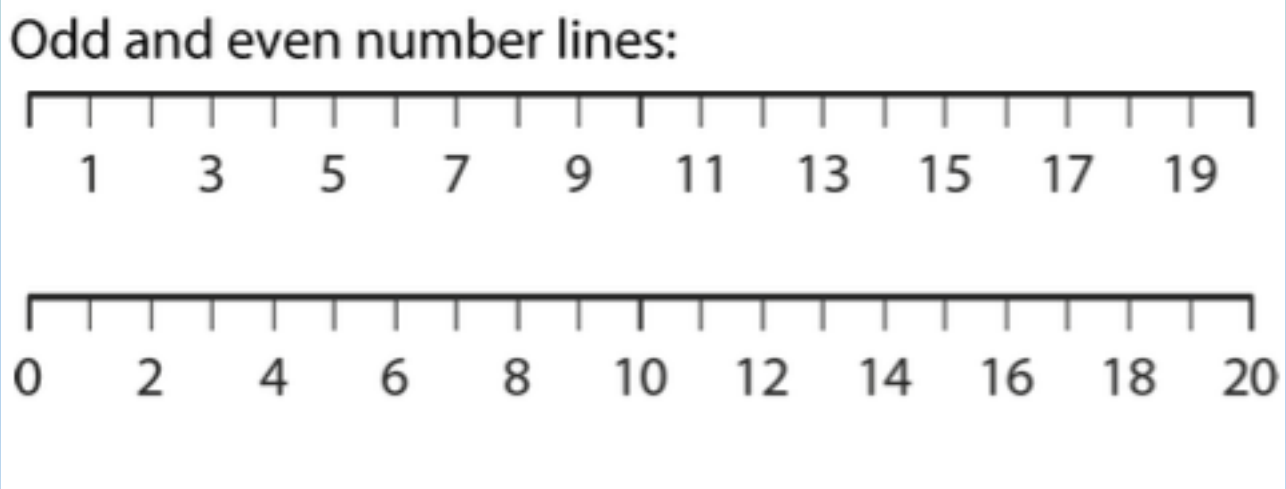

- A number is even if the ones digit is even; it can be made from groups of two.
- A number is odd if the ones digit is odd; it can't be made from groups of two.

Activity 1: Question 1

'Put each number into the correct box according to whether it is odd or even.'

Odd	Even

5	6	10	9	1
15	16		19	11

Odd/even missing number sequences:

12		16

19		15

	11			17

Activity 1: Question 2

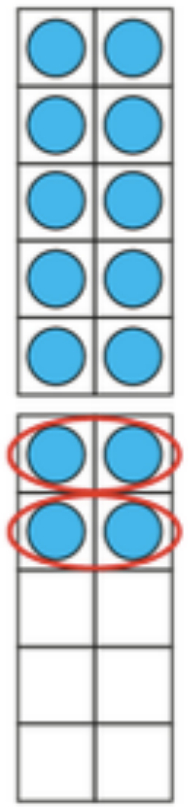

14

even

If I know 14 is an even number, what do I know about
24
34
44
54
64

Are they odd or even? Why?

Can you write your own choose a number
Is it odd or even?
Do you you any other numbers with the same amount of ones?
Are they odd or even? Why?

Activity 1: Question 3

True or false.

1. Miss Clare says any number that ends in a zero if an even number.
2. Mrs Tucker says five is an odd number so fifteen is an odd number.
3. Sixteen is an odd number.

Challenge

True or false

- Thirteen is an odd number because one is an odd number.

Patterns and Connections

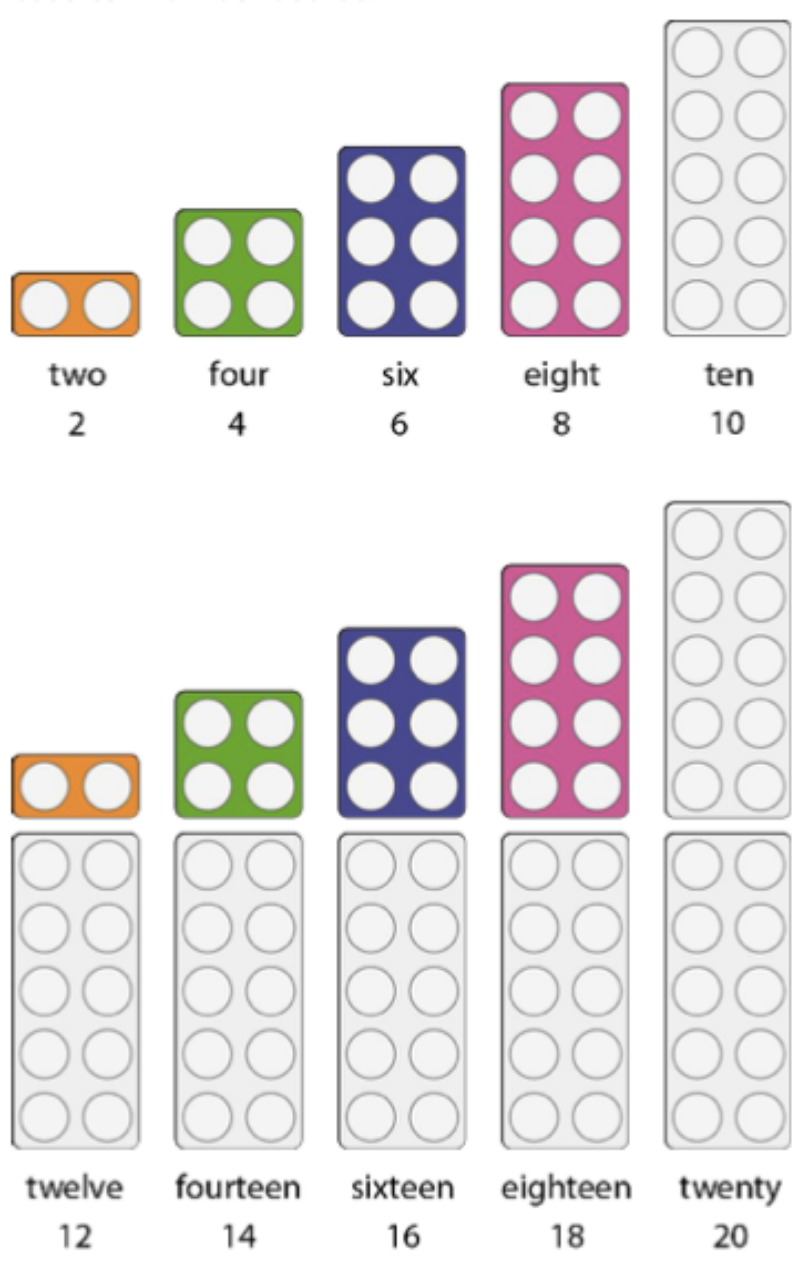

True or false?

$3 + 1 < 4$

$3 = 3$

$5 > 4 + 2$

- Skip count in 2’s.

Activity 2: Question 1

How many wheels are there? Count in groups of twos.

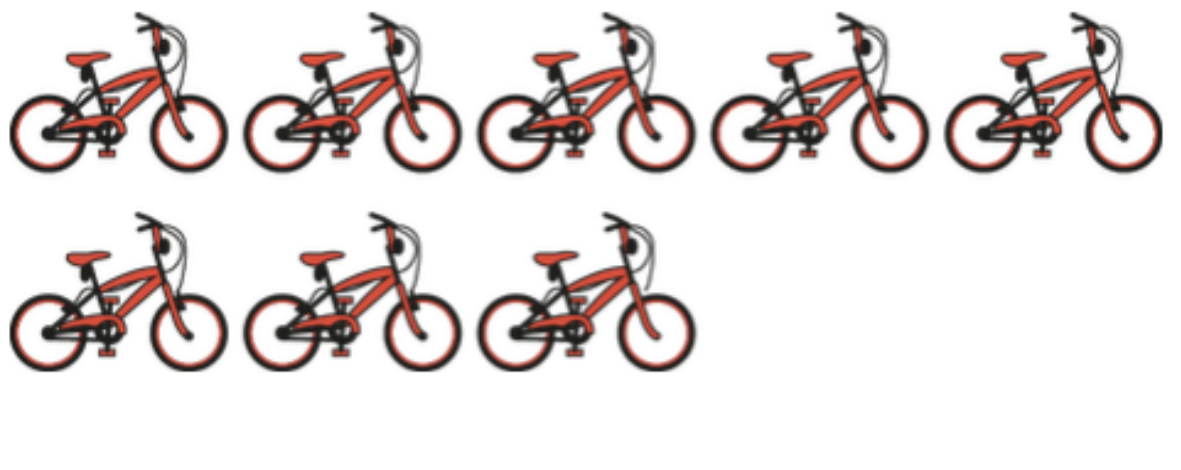

How many pairs of shoes are there? Count in groups of twos.

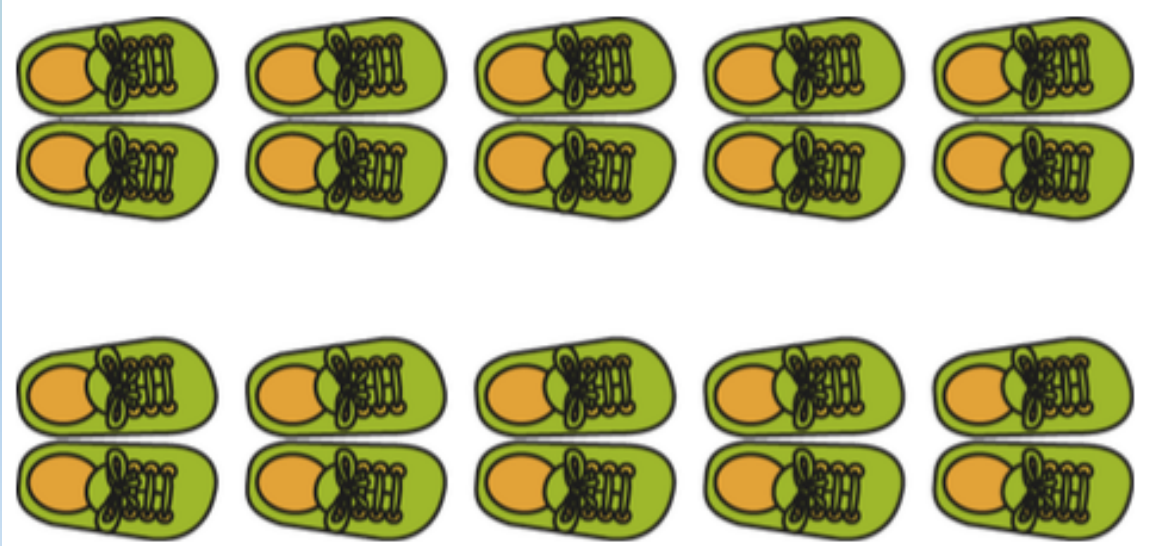

Activity 2:

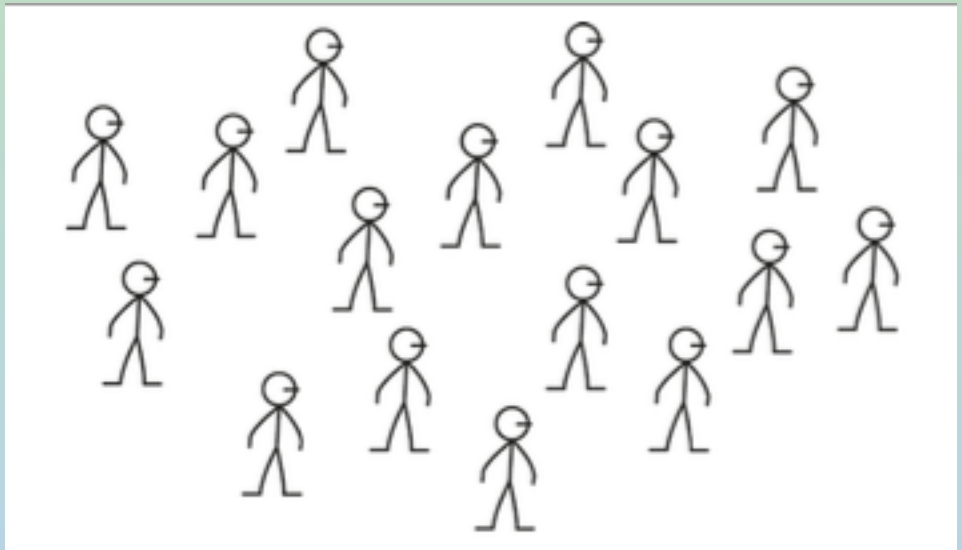

Question 2

How many people?
Can you count in twos? Which is the quickest way?
(circle groups of 2)

Activity 2: Question 3

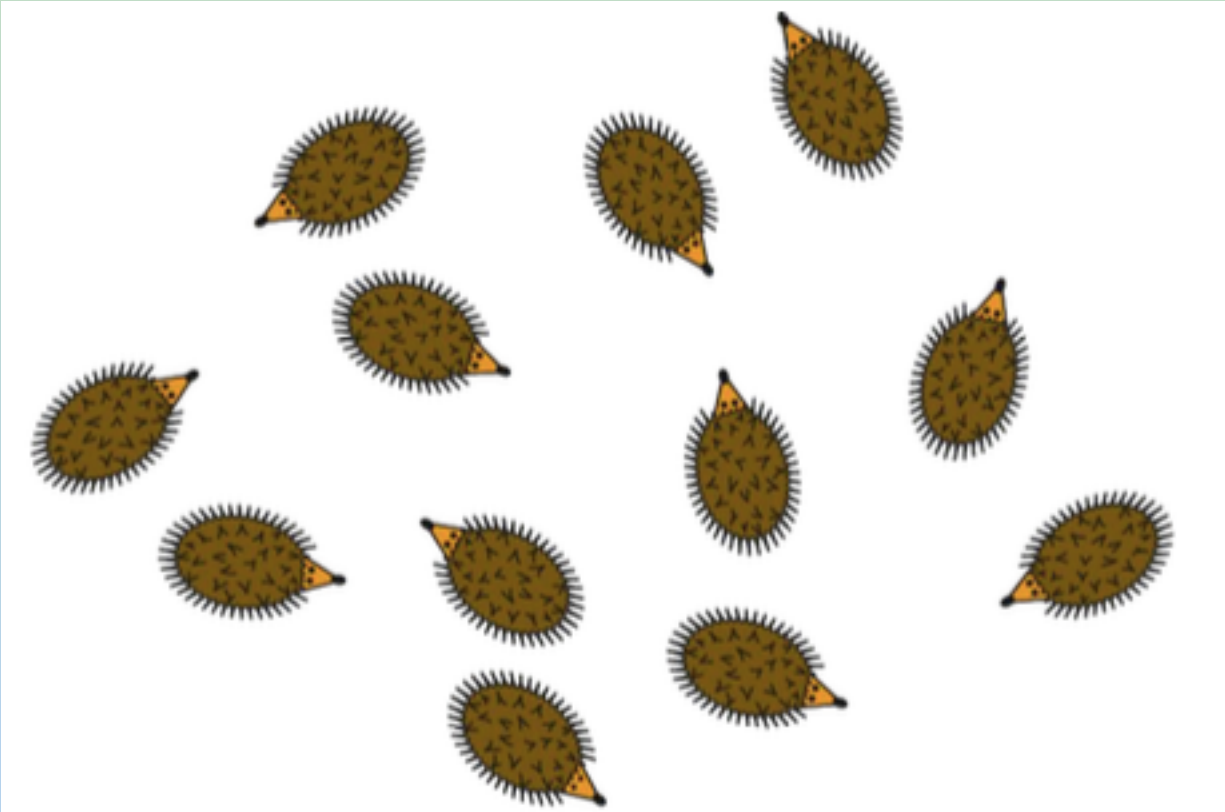

How many hedgehogs?
Circle in groups of 2 and count.

Challenge

Count in 2s backwards to complete the number track.

?	?	?	40	42	44	46

2 less 2 less 2 less 2 less 2 less 2 less

If you continue counting, will you say the number 25?

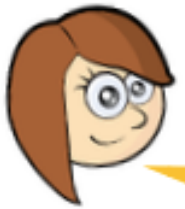

Rosie counts back from 50 in 2s.
Amir counts up from 12 in 2s.

50, 48, 46, 44...

12, 14, 16...

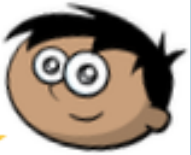

They say their numbers together.
Who will say 30 first.