Year 1 Maths
Week 11

Games

- https://www.topmarks.co.uk/money/coins-game
- https://www.topmarks.co.uk/Search.aspx?q=coin%20games
- https://www.bbc.co.uk/bitesize/topics/zp8dmp3

Patterns and Connections

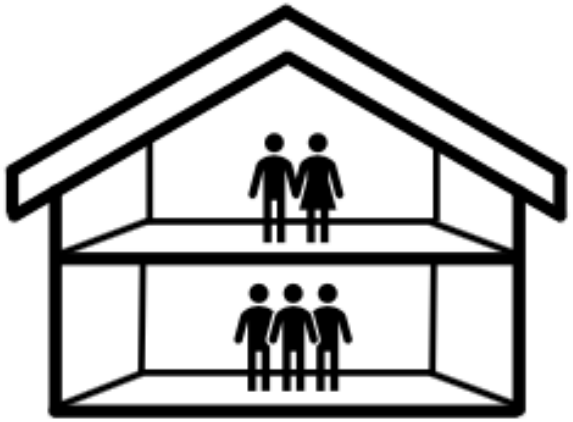

	people upstairs
	people downstairs
5	people in total

Counting coins

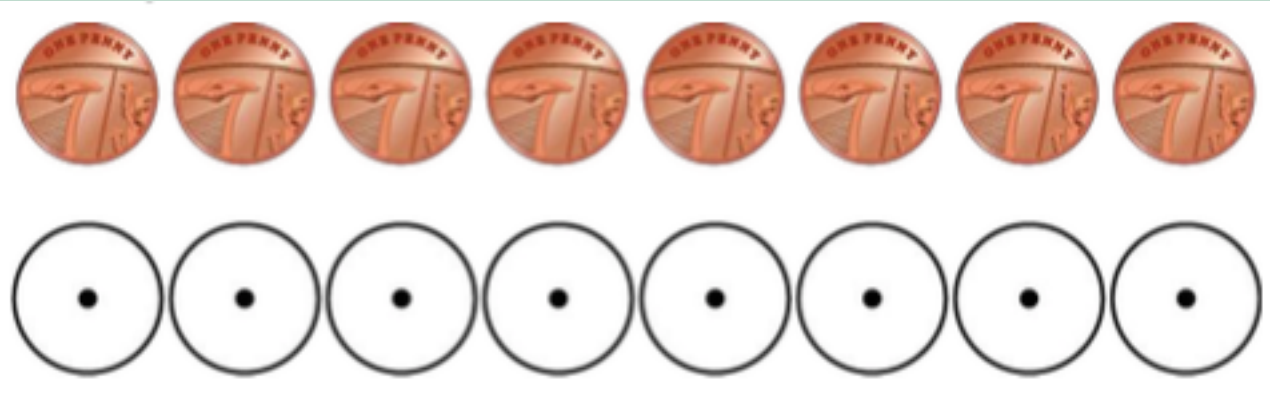

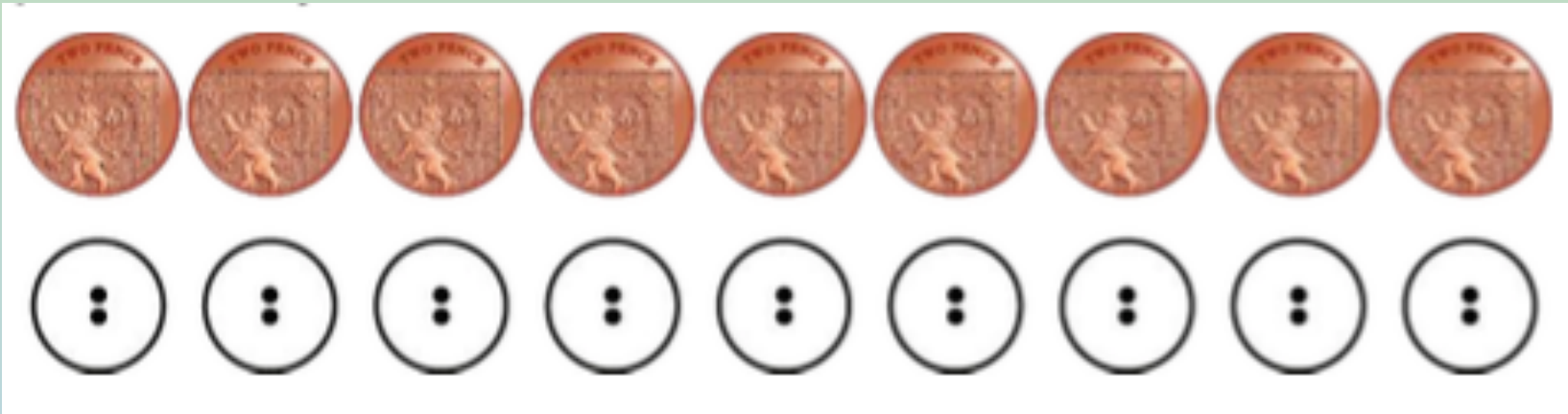

How many pennies?

Look at the two pence coins, count in twos how much do I have altogether?

Activity 1:

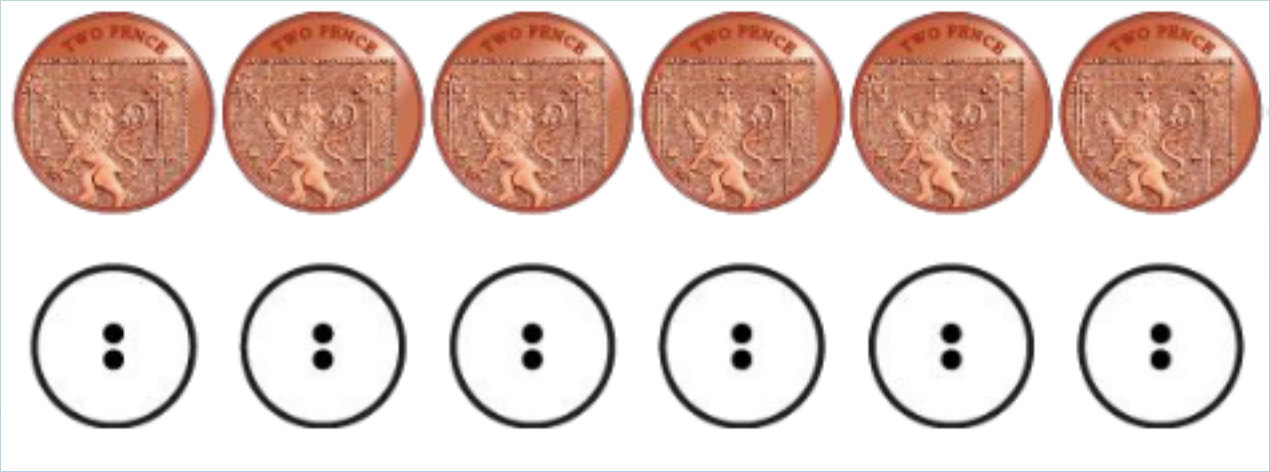

Question 1

Miss Clare says she has a total of 6p. Is she correct or incorrect? Explain your answer.

Activity 1: Question 2

I have three two pence coins.
What is the total value of the coins?

Activity 1: Question 3

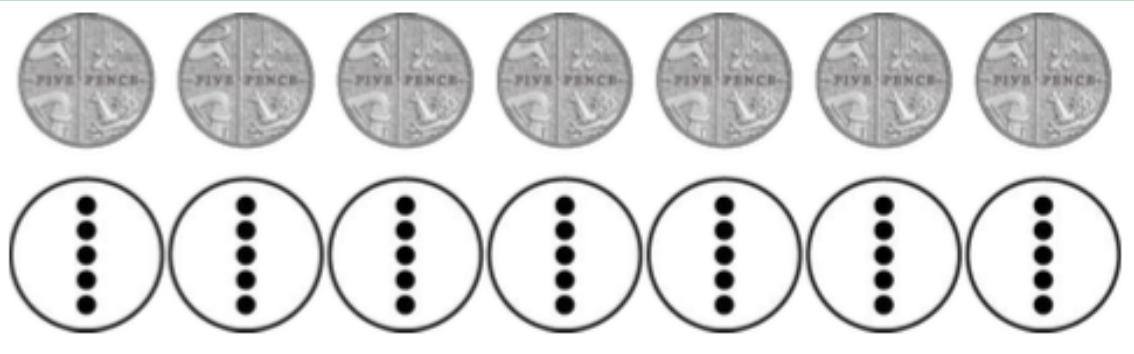

Can count in 5’s to tell me my value?

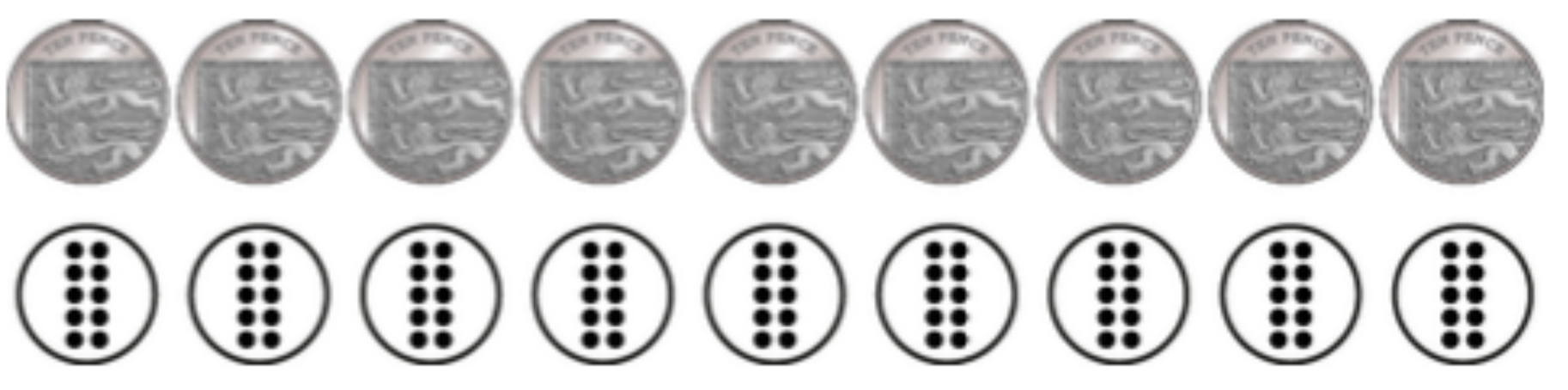

Can count in 10’s to tell me my value?

Challenge

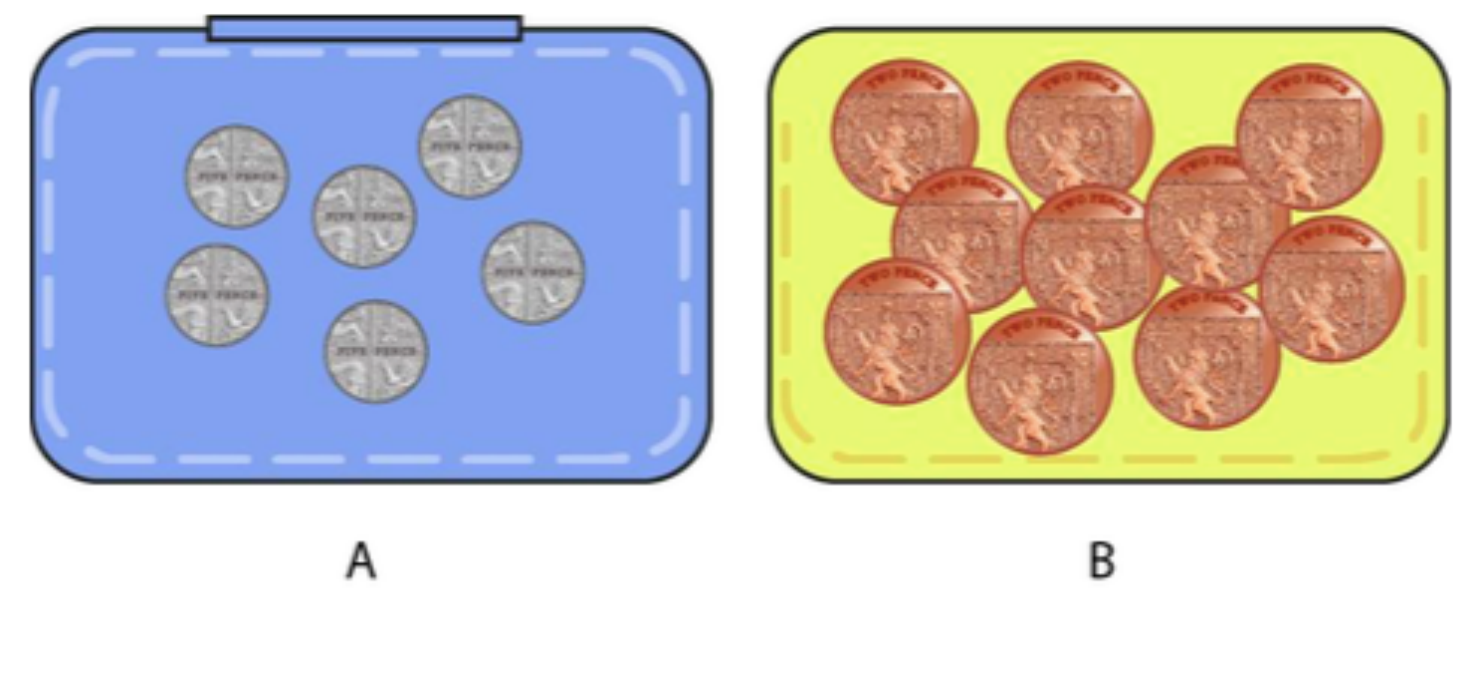

Which purse would you rather have? Why?

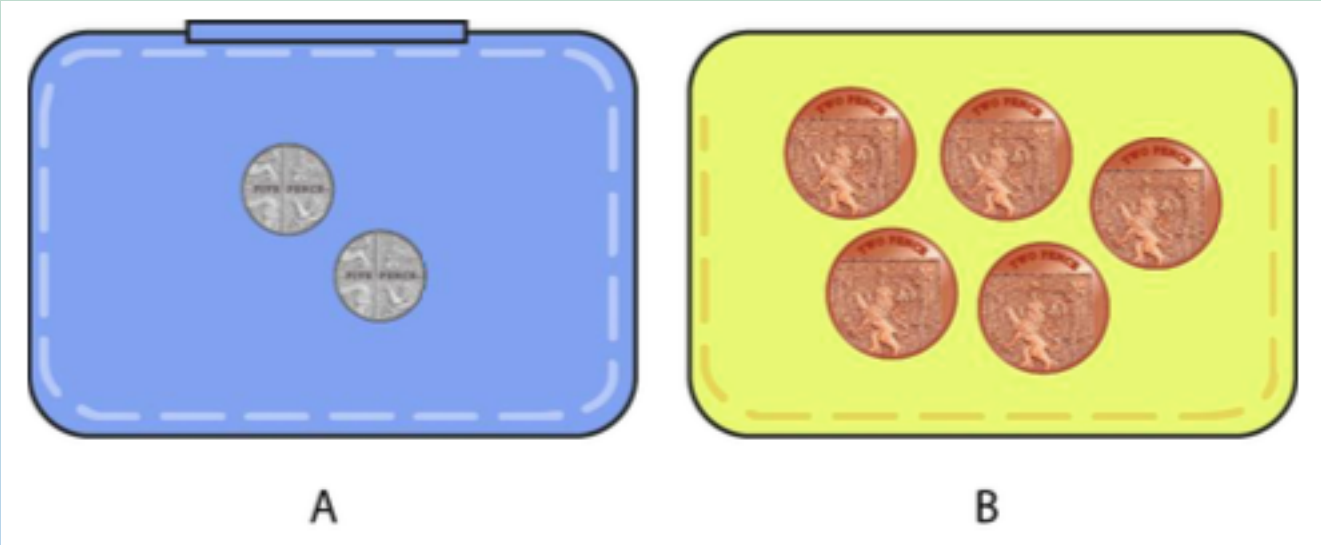

Which purse would you rather have?

Can you draw another purse with the same amount in using different coins?
How many different ways can you find?

Patterns and Connections

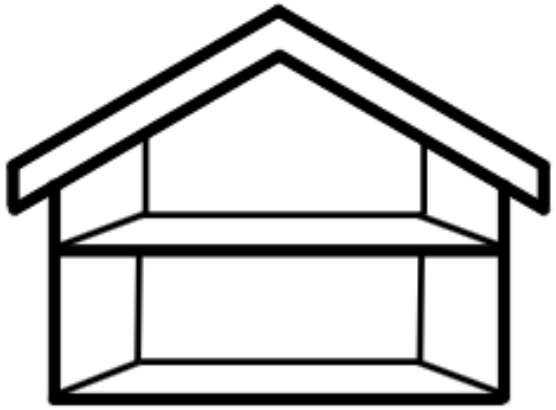

2 people upstairs

4 people downstairs

people in total

Activity 2:

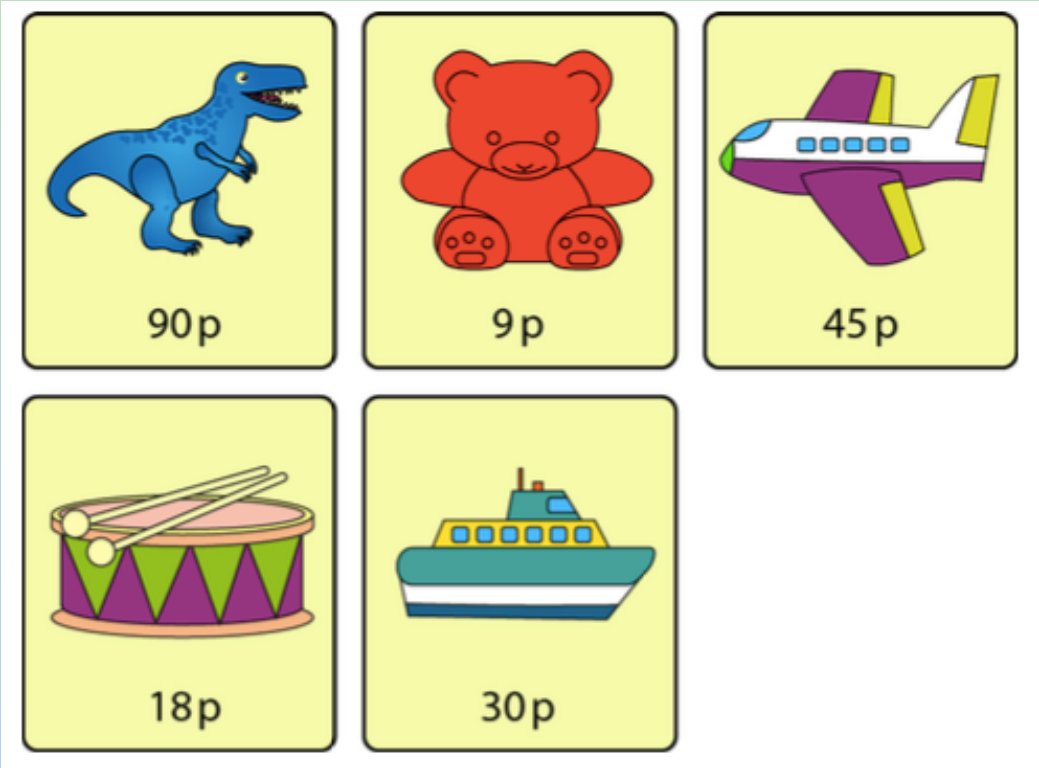

Question 1

Using 1p, 2p, 5p, 10p coins can you make the different amounts?

Activity 2:

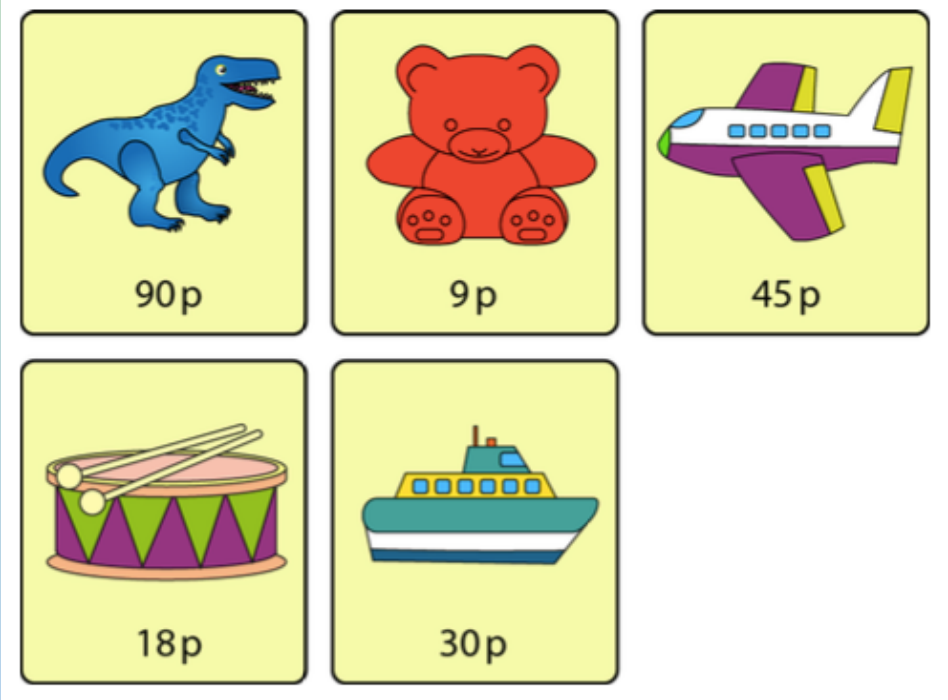

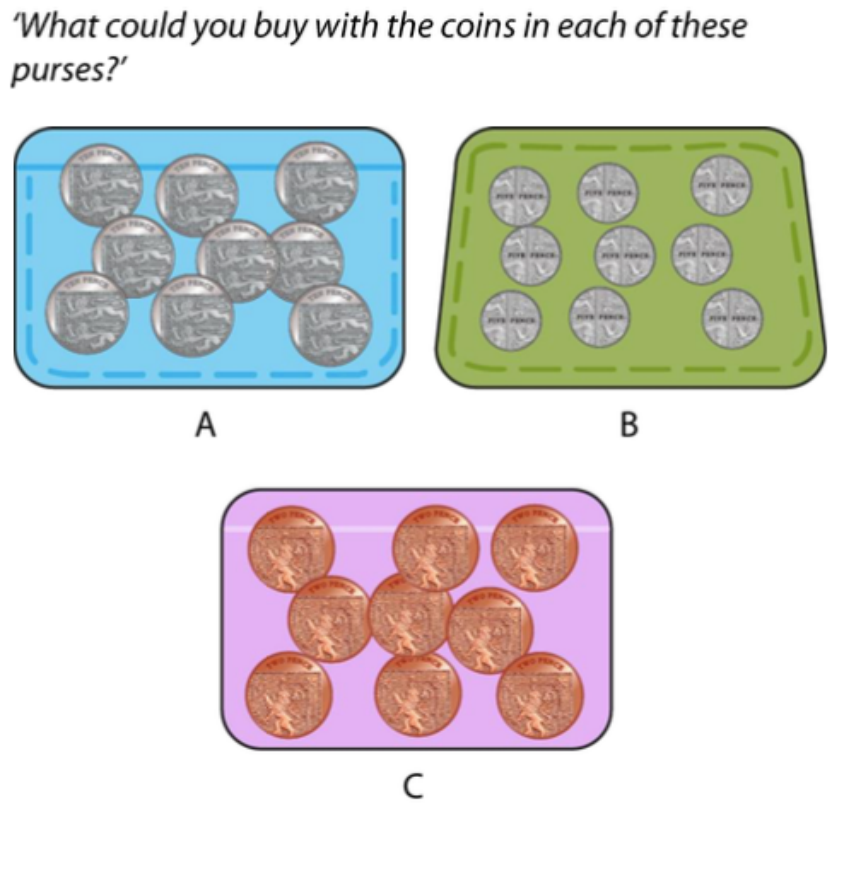

Question 2

Activity 2:

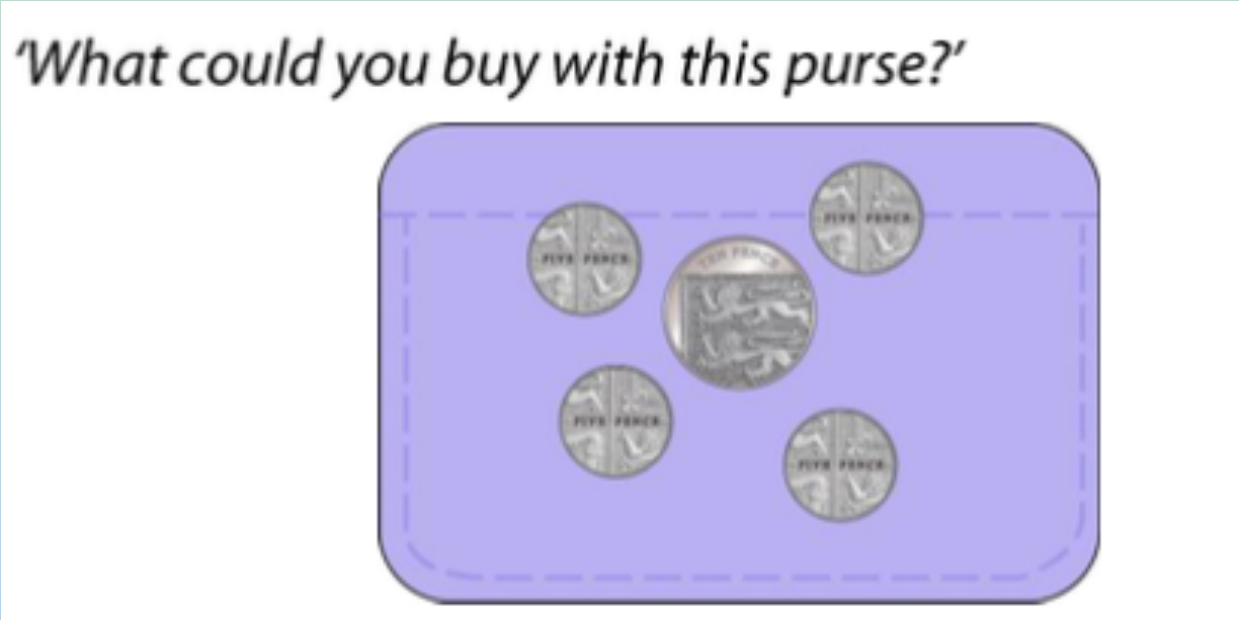

Question 3

Challenge

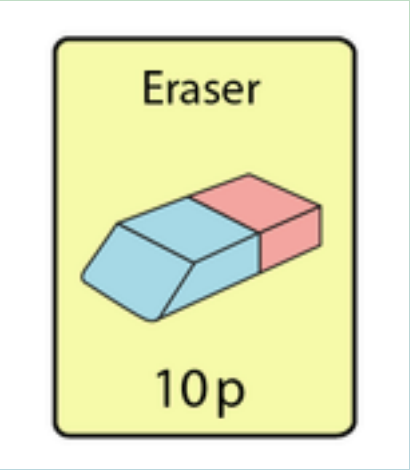

How many one pence coins would you need to buy this rubber?

How many two pence coins would you need to buy this rubber?

How many five pence coins would you need to buy this rubber?

How many ten pence coins would you need to buy this rubber?