Maths :- We will be looking at counting in 10's

Look at PowerPoint 1

Activity sheet 1:

You can write your answers in your books or on paper. Just answer the questions that you feel confident with. I will send the answers out later in the week for you to check. Tweet me any questions and I will do what I can to help.

Question 1:

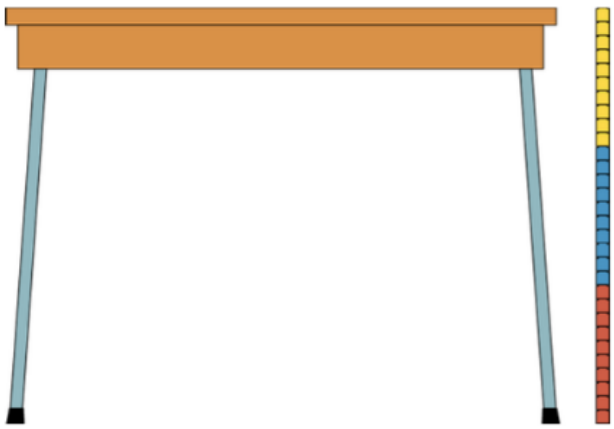

How many cubes tall is this table?
How many tens is this?

Question 2: Can you fill in the missing numbers? Can you spot a pattern? Practise counting forwards and backwards or starting from different points.

Choose a multiple of 10 can you say the previous number? Can you tell me the next number?
E.g. Previous multiple is 30 40 Next multiple is 50

0		20	30		50		70

If you counted back from 50 in tens, would you say 60? Can you explain?

Question 3:

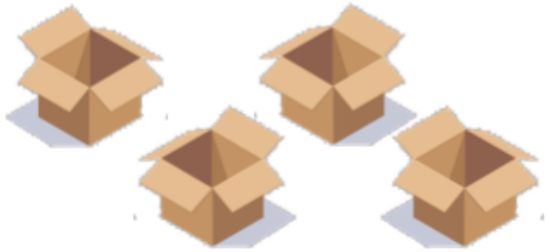

Each box will hold 10 teddies.

Does she have enough boxes to pack 50 teddies?

Activity sheet 2:

Look at PowerPoint 2

Question 1:

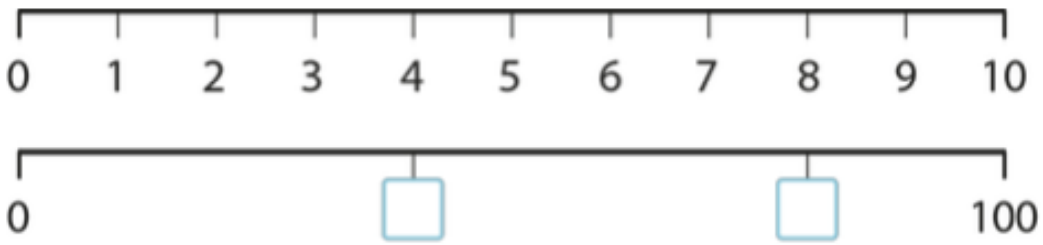

Using the number line - Can you write down the two missing numbers?

Question 2:

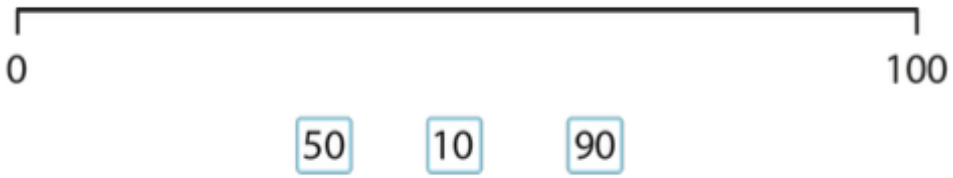

Estimate where these numbers would go on the number line.

Question 3:

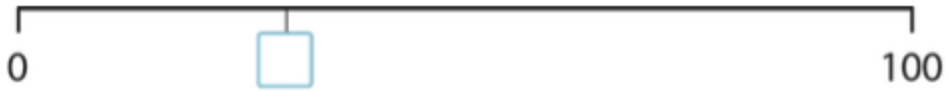

Which multiple of 10 is this number?

Question 4:

'Where does seventy lie on this number line?'

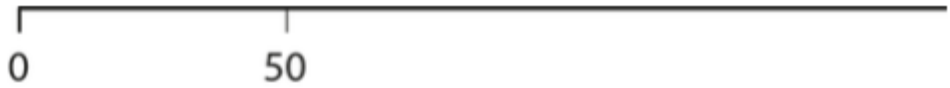

'Where does forty lie on this number line?'

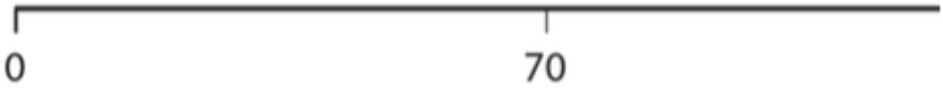

Additional maths activities if you would like to do more: -

https://youtu.be/Rd5DBkP9avw

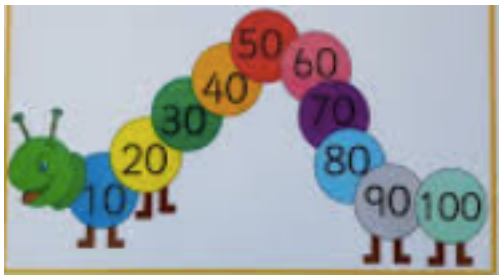

Draw your own caterpillar count in 10s.

Make your own set of cards with multiples of 10- can you order them? If I take a card away which one is missing? How do you know?