Year 2 home learning week commencing 8th June 2020

Maths

This is our last week of learning about money. Here's the video I have made for you:
https://www.youtube.com/watch?v=6SaREbVg550

Activity 1

Watch the first part of the video then answer the questions below:

1.

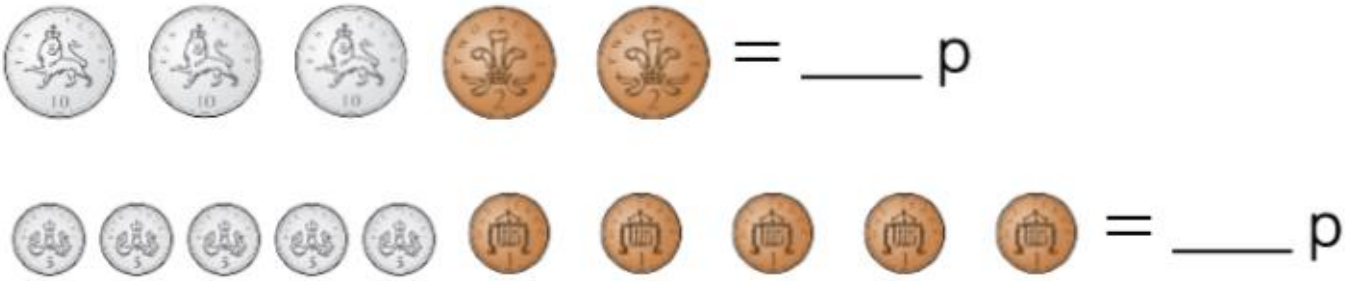

Count the money:

2.

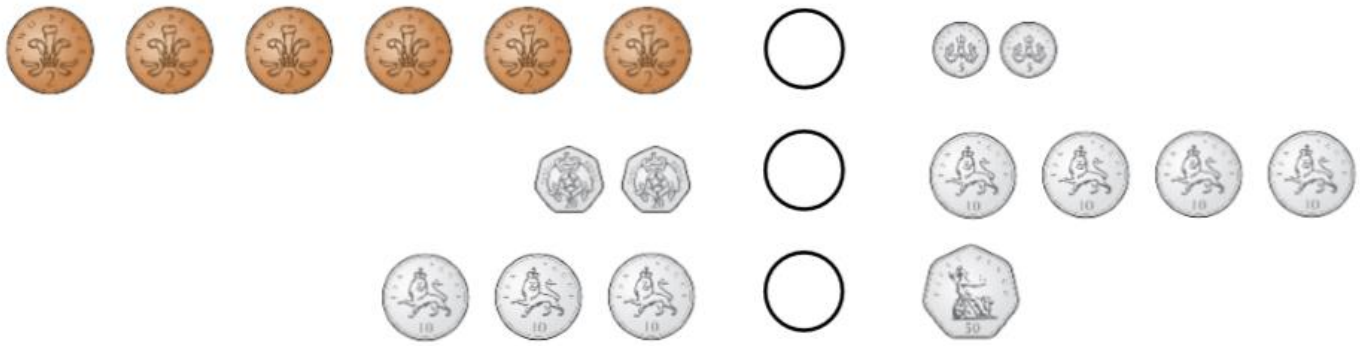

Use the symbols < (less than) > (greater than) or = (the same as) to compare the amounts of money shown:

3.

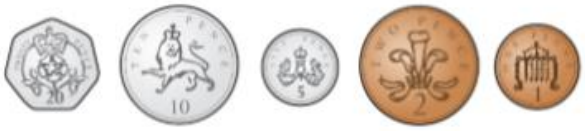

Jack selects four of these coins.

He can use the coins more than once.

What total could he make?

What is the lowest total?

What is the greatest total?

Activity 2

Watch the second part of the video then answer the questions below:

1.

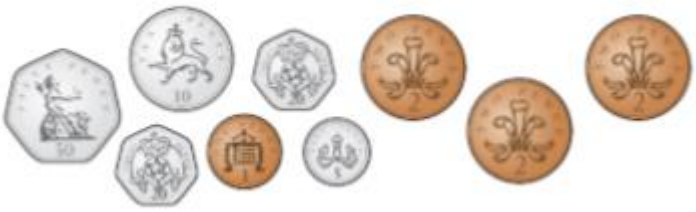

Circle 56 p.

2.

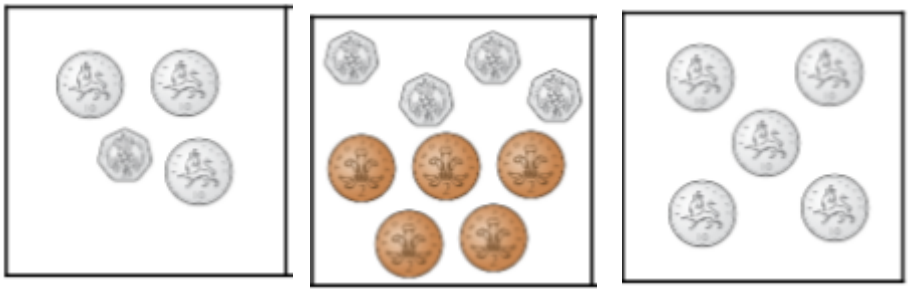

Circle the box which does NOT show 50p:

3.

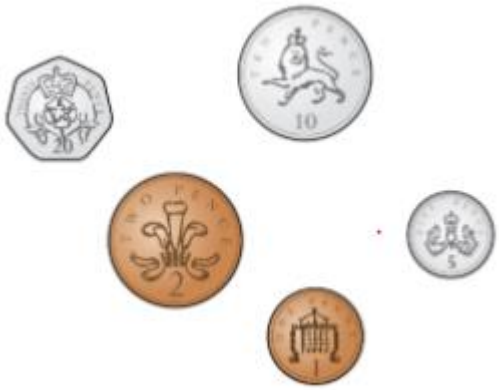

Make 30p 3 different ways using the coins below. You can use each coin more than once.