# Year 2 home learning week commencing 6th July 2020

## Maths

This week, we are looking at non-unit fractions (where the numerator is greater than one). Watch the video I have made for you here then do activities 1 and 2.
https://youtu.be/4ISZdfI8ycE

Activity 1

1.

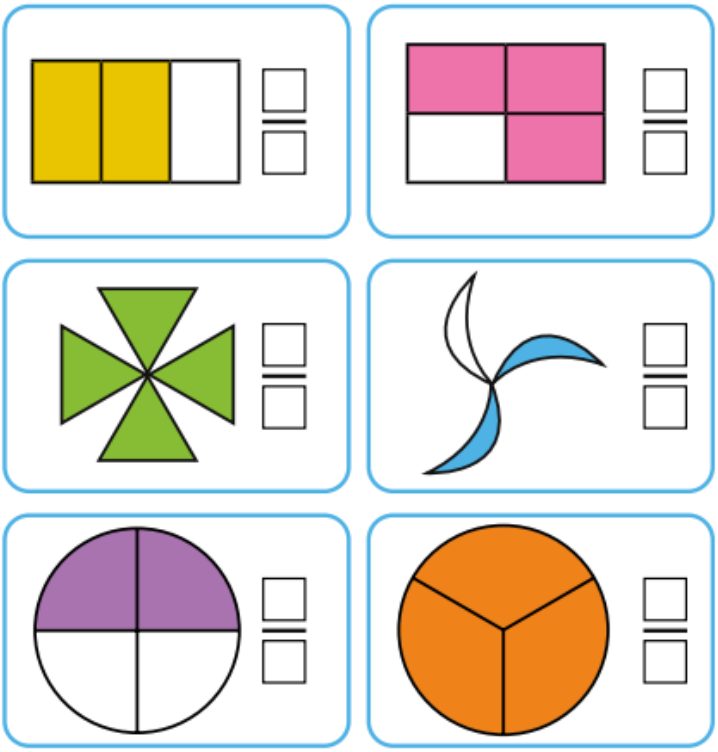

Fill in the numerator and denominator to show the shaded fraction of each shape:

2.

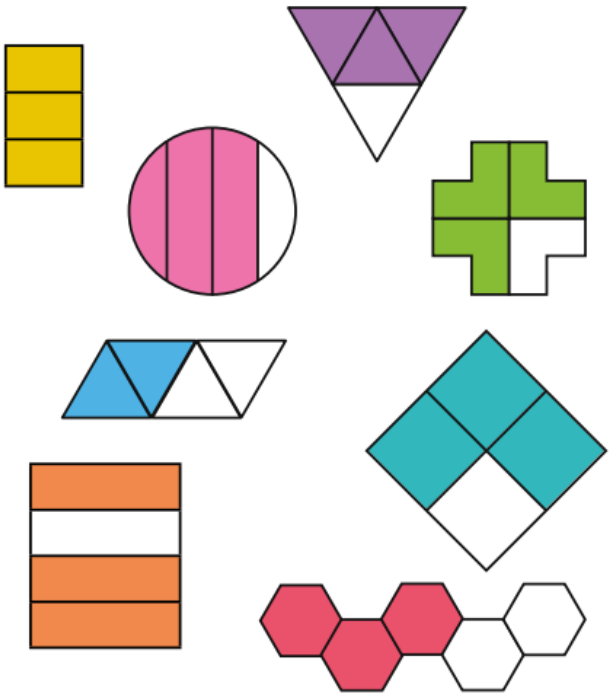

Circle the shapes where ¾ (three quarters) is shaded:

3.

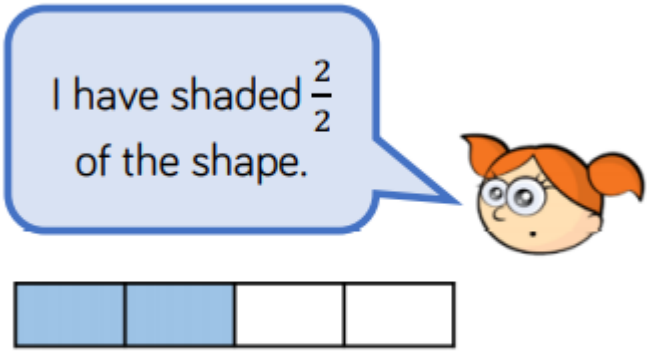

Alex says,

What mistake might Alex have made?

Activity 2

1.

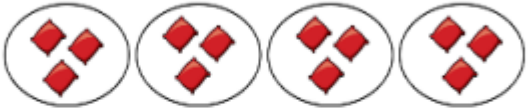

Amir shares 12 beanbags into 4 equal groups.
Use the image to complete the sentences.

One quarter of 12 is equal to _____
Two quarters of 12 is equal to _____
Three quarter of 12 is equal to _____
Four quarters of 12 is equal to _____

2.

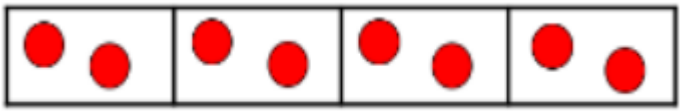

What is three quarters of eight? Use the picture to help you:

3.

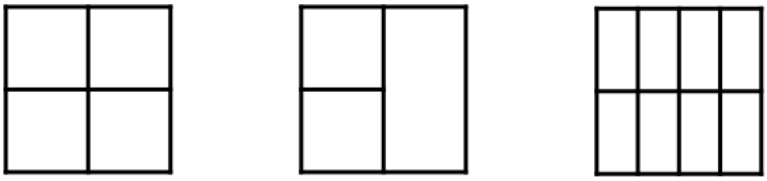

Draw

***Shade $\frac{3}{4}$ of each shape.***